Number One Formation

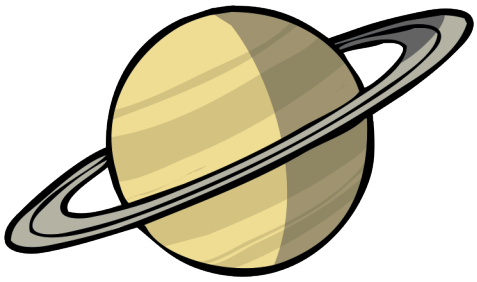

Trace over these numbers and then write your own below.

1

1 1 1 1 1 1 1

How many can you count? Write the answer in the circle.

visit twinkl.com

Number Two Formation

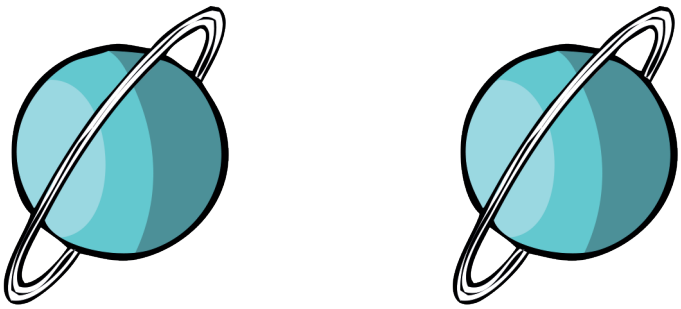

Trace over these numbers and then write your own below.

2

2 2 2 2 2 2 2

How many can you count? Write the answer in the circle.

visit twinkl.com

Number Three Formation

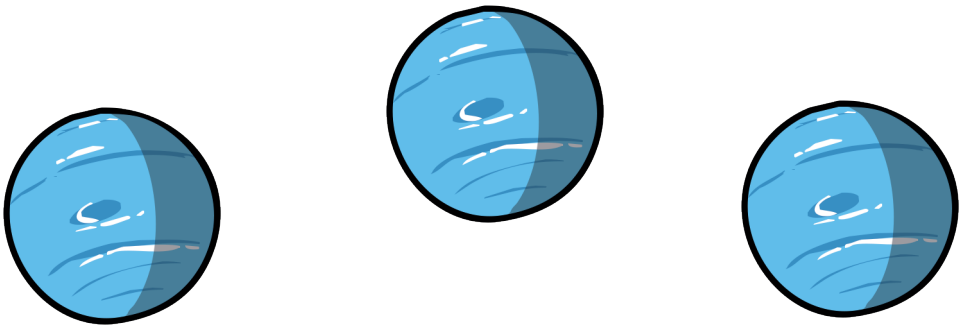

Trace over these numbers and then write your own below.

3

3 3 3 3 3 3 3

How many can you count? Write the answer in the circle.

visit twinkl.com

Number Four Formation

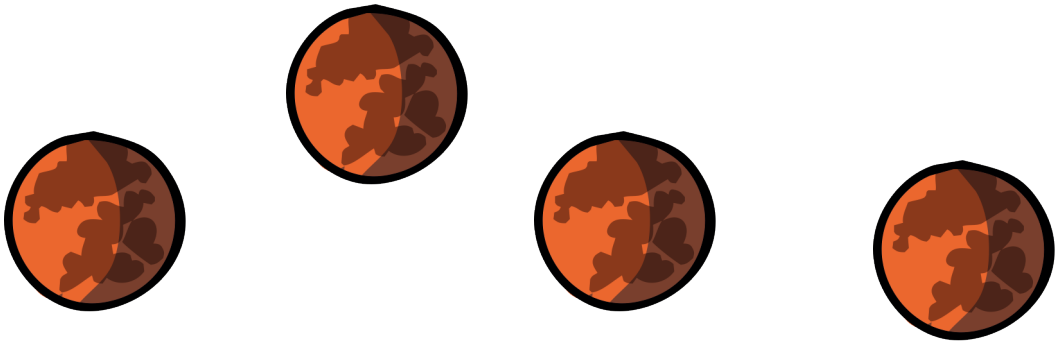

Trace over these numbers and then write your own below.

4

4 4 4 4 4 4 4

How many can you count? Write the answer in the circle.

visit twinkl.com

Number Five Formation

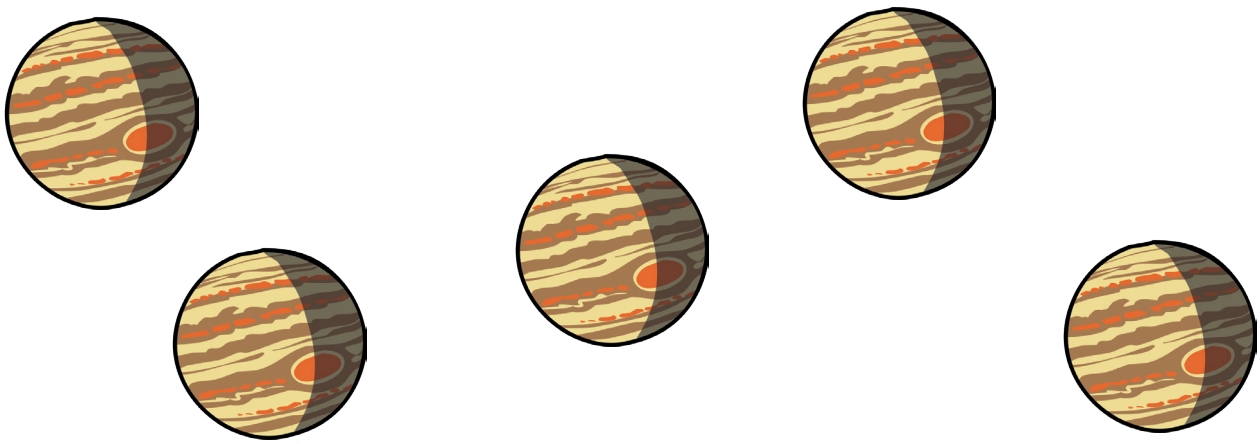

Trace over these numbers and then write your own below.

5

5 5 5 5 5 5 5

How many can you count? Write the answer in the circle.

visit twinkl.com

Number Six Formation

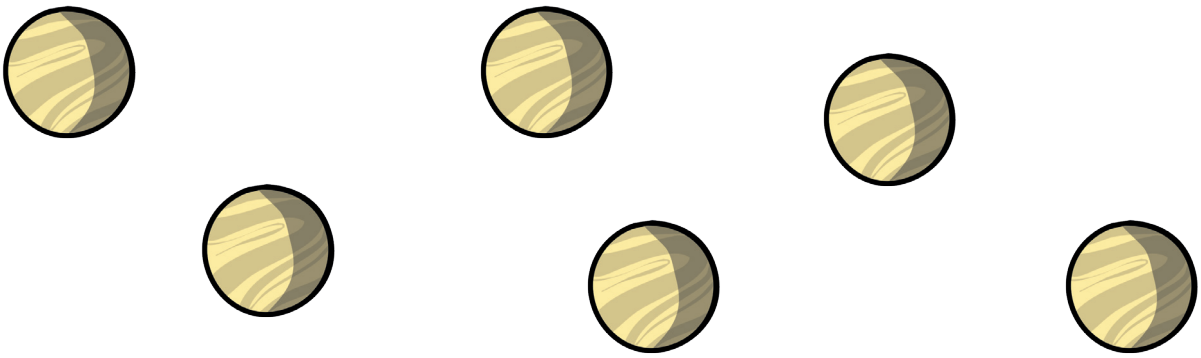

Trace over these numbers and then write your own below.

6

6 6 6 6 6 6 6

How many can you count? Write the answer in the circle.

visit twinkl.com

Number Seven Formation

Trace over these numbers and then write your own below.

7

7 7 7 7 7 7 7

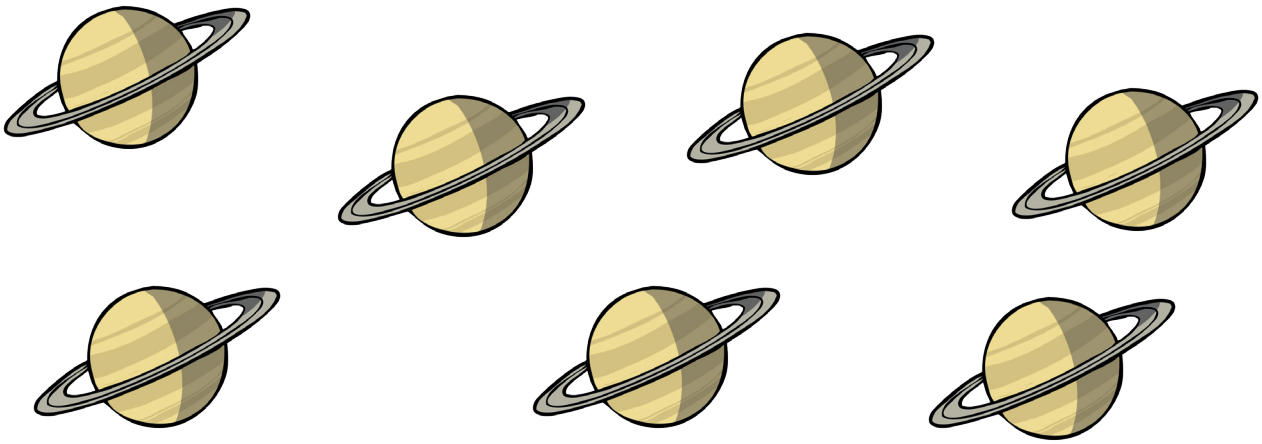

How many can you count? Write the answer in the circle.

visit twinkl.com

Number Eight Formation

Trace over these numbers and then write your own below.

8

8 8 8 8 8 8 8

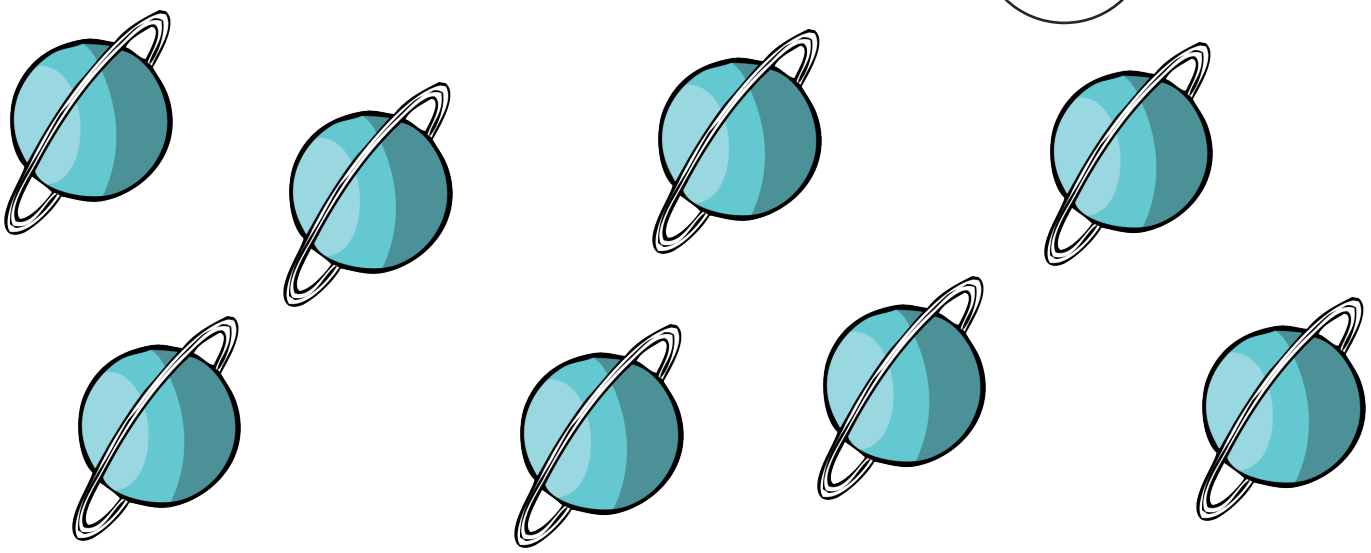

How many can you count? Write the answer in the circle.

visit twinkl.com

Number Nine Formation

Trace over these numbers and then write your own below.

9

9 9 9 9 9 9 9

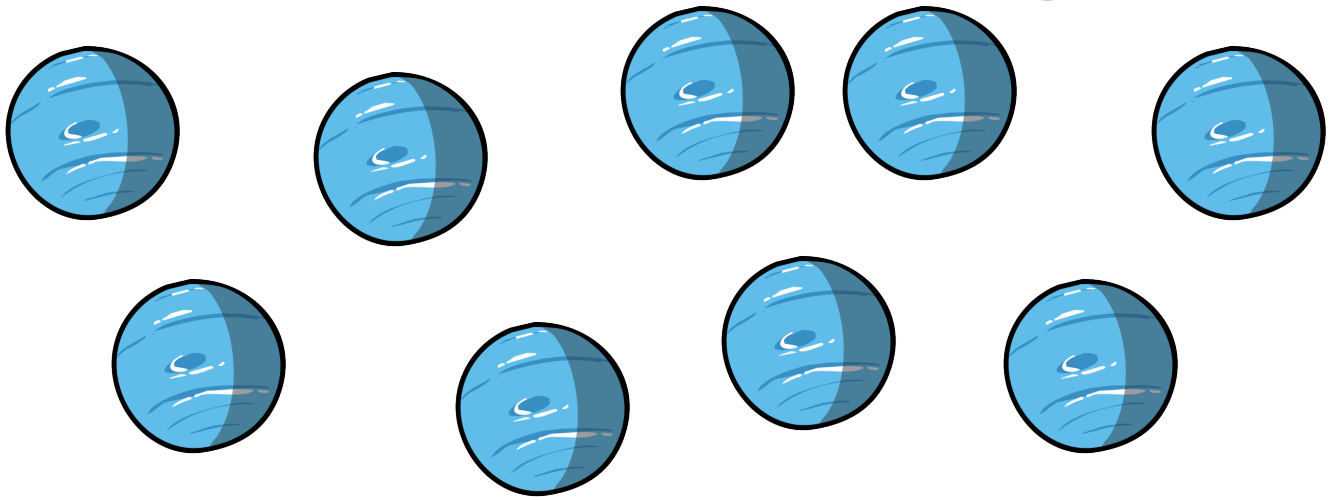

How many can you count? Write the answer in the circle.

visit twinkl.com

Number Ten Formation

Trace over these numbers and then write your own below.

10

10 10 10 10

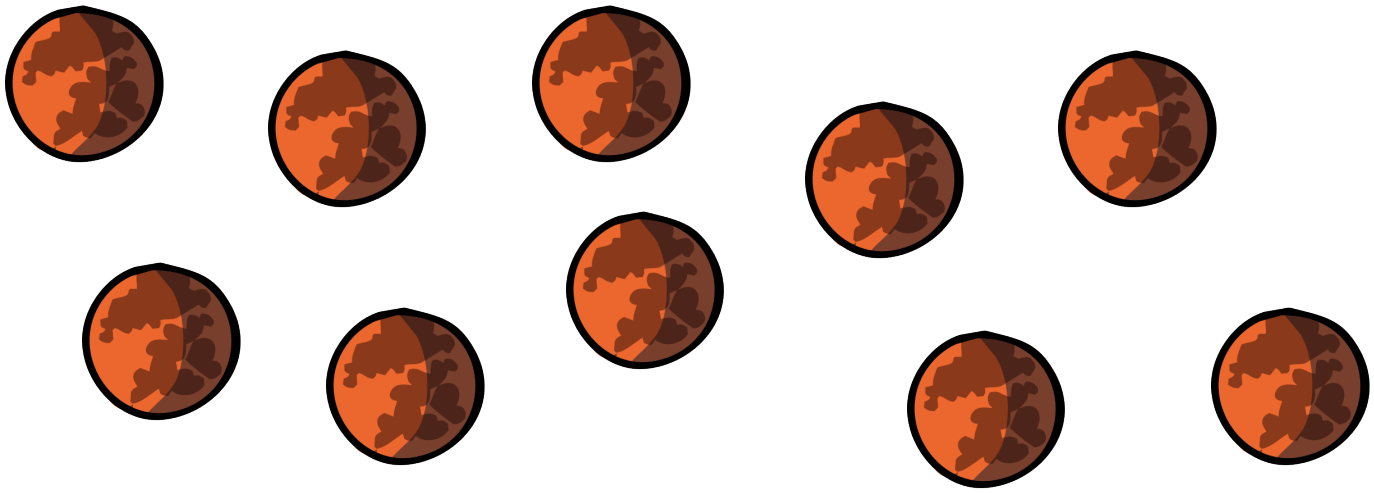

How many can you count? Write the answer in the circle.

visit twinkl.com

Number Eleven Formation

Trace over these numbers and then write your own below.

11

11 11 11 11 11

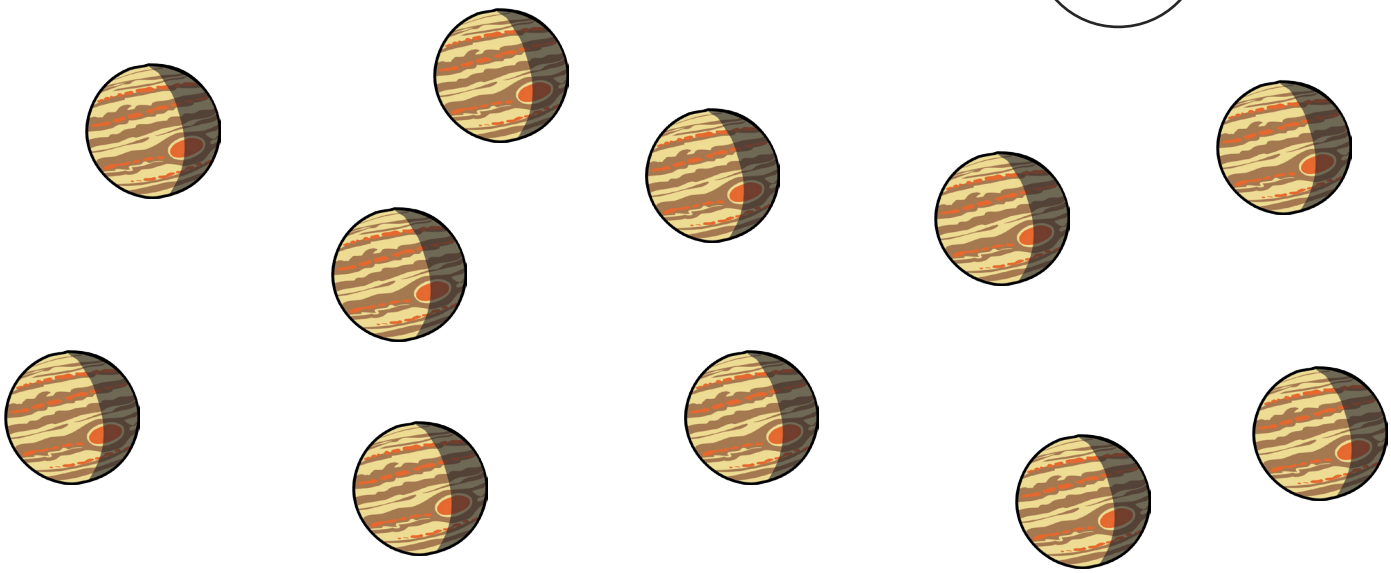

How many can you count? Write the answer in the circle.

visit twinkl.com

Number Twelve Formation

Trace over these numbers and then write your own below.

12

12 12 12 12

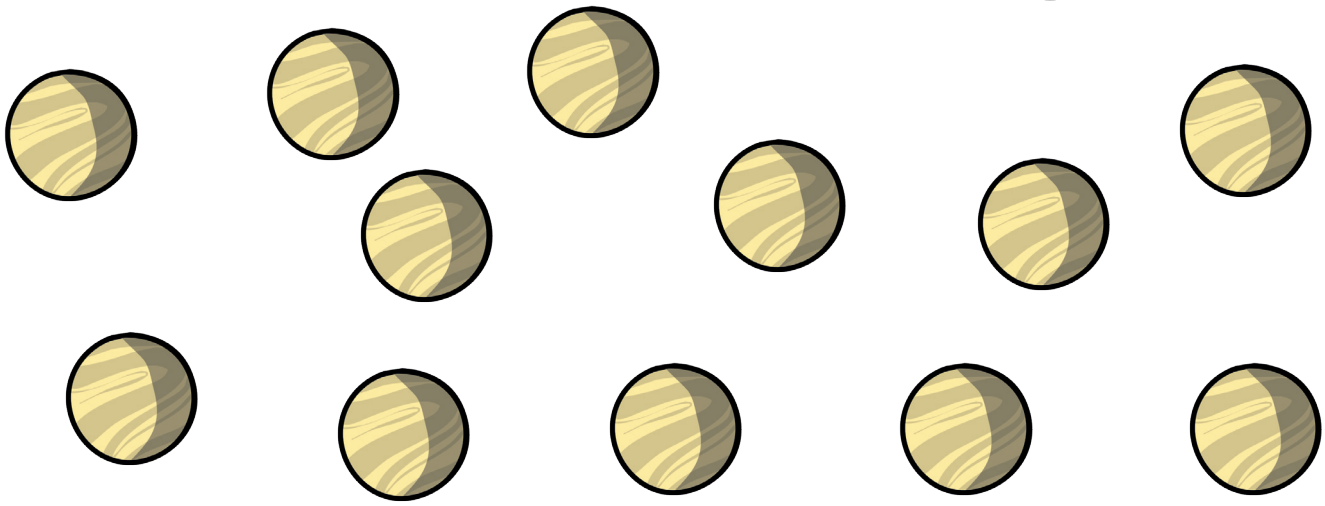

How many can you count? Write the answer in the circle.

visit twinkl.com

Number Thirteen Formation

Trace over these numbers and then write your own below.

13

13 13 13 13

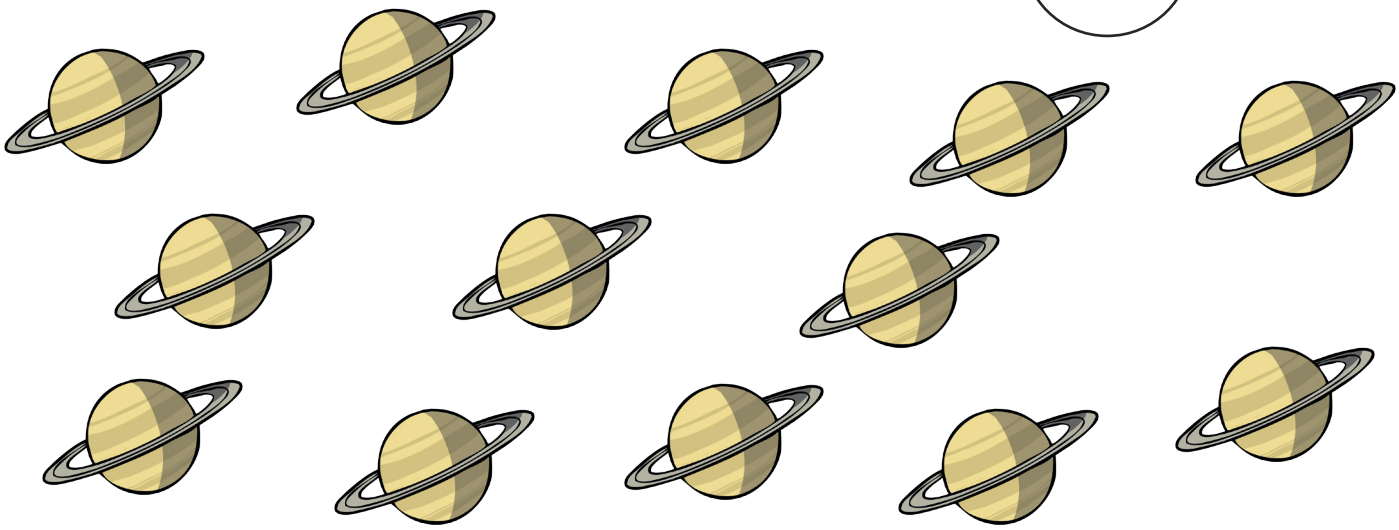

How many can you count? Write the answer in the circle.

visit twinkl.com

Number Fourteen Formation

Trace over these numbers and then write your own below.

14

14 14 14 14

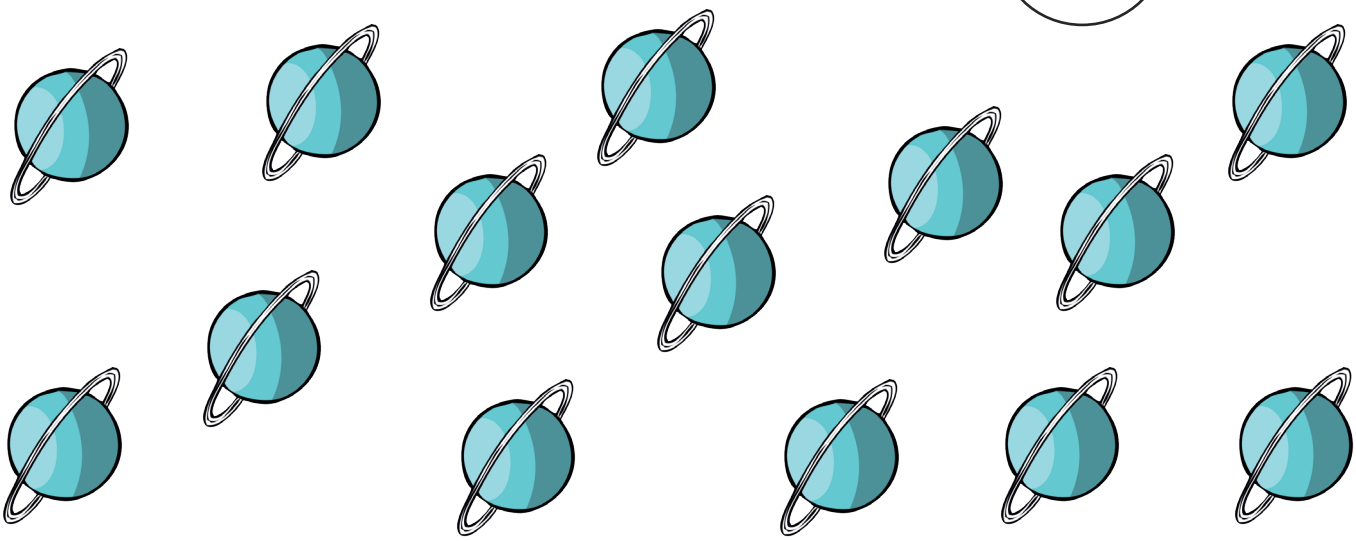

How many can you count? Write the answer in the circle.

visit twinkl.com

Number Fifteen Formation

Trace over these numbers and then write your own below.

15

15 15 15 15

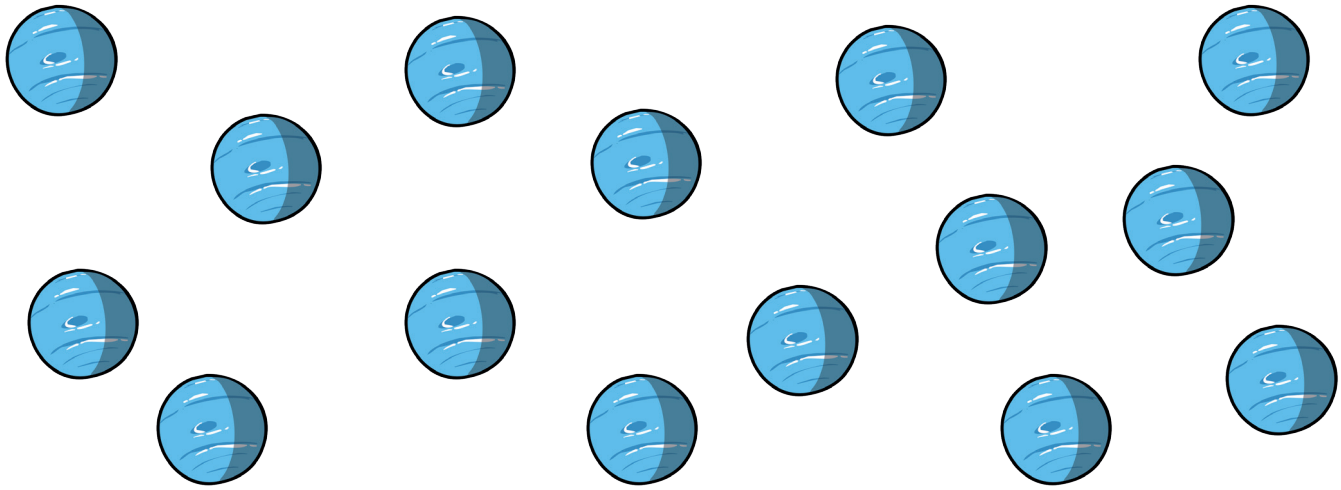

How many can you count? Write the answer in the circle.

visit twinkl.com

Number Sixteen Formation

Trace over these numbers and then write your own below.

16

16 16 16 16

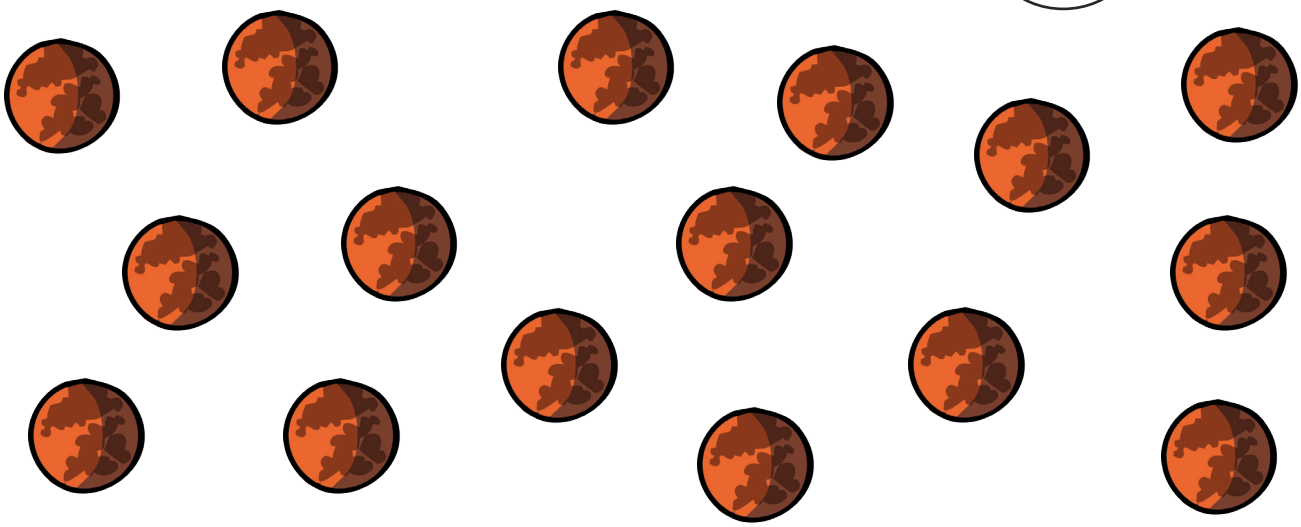

How many can you count? Write the answer in the circle.

visit twinkl.com

Number Seventeen Formation

Trace over these numbers and then write your own below.

17

17 17 17 17

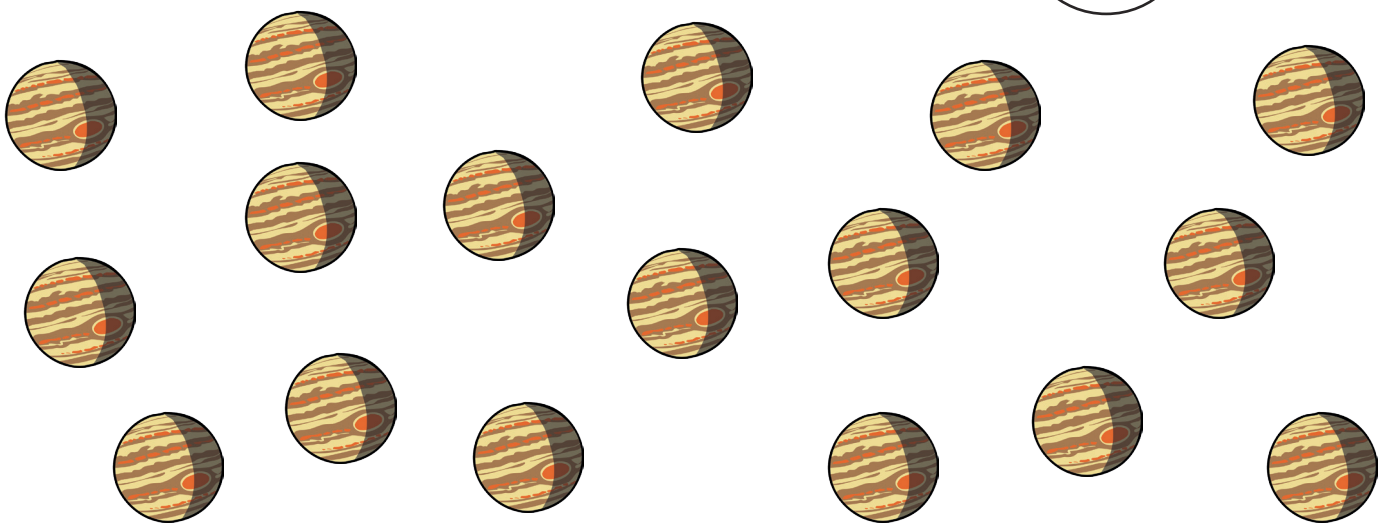

How many can you count? Write the answer in the circle.

visit twinkl.com

Number Eighteen Formation

Trace over these numbers and then write your own below.

18

18 18 18 18

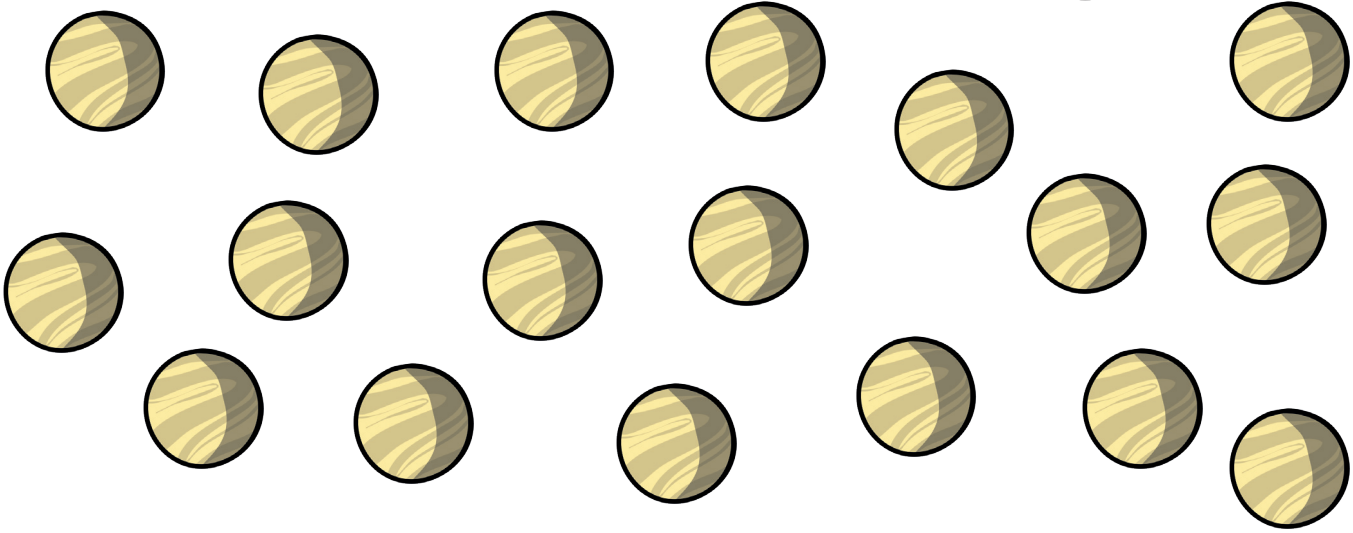

How many can you count? Write the answer in the circle.

visit twinkl.com

Number Nineteen Formation

Trace over these numbers and then write your own below.

19

19 19 19 19

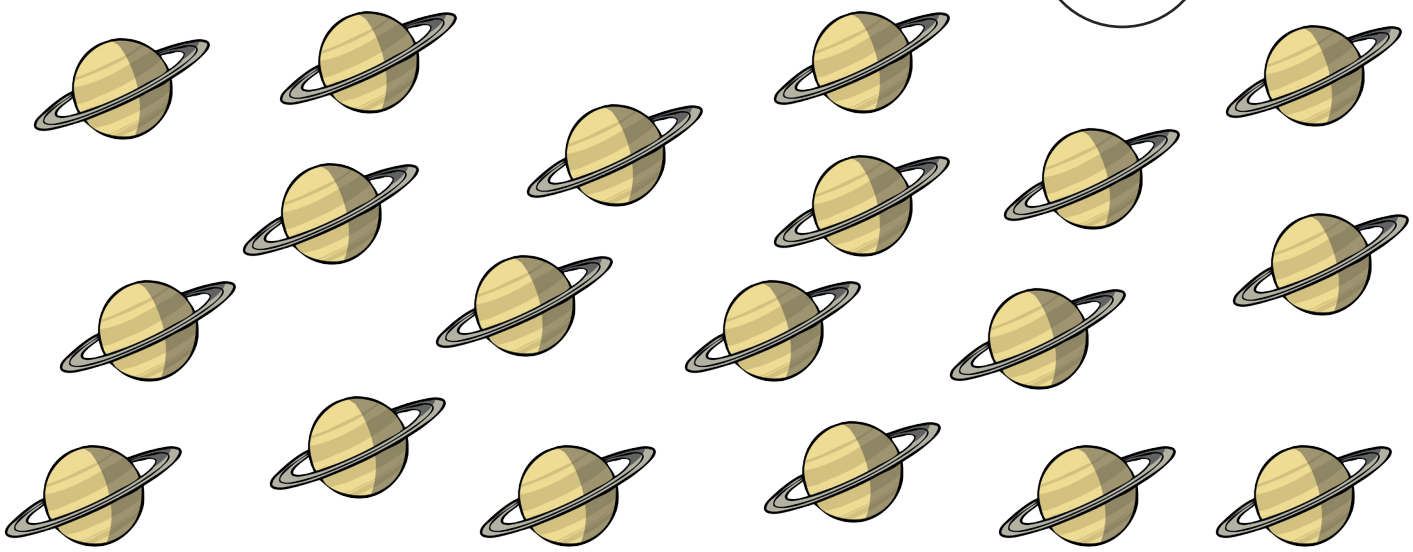

How many can you count? Write the answer in the circle.

visit twinkl.com

Number Twenty Formation

Trace over these numbers and then write your own below.

20

20 20 20 20

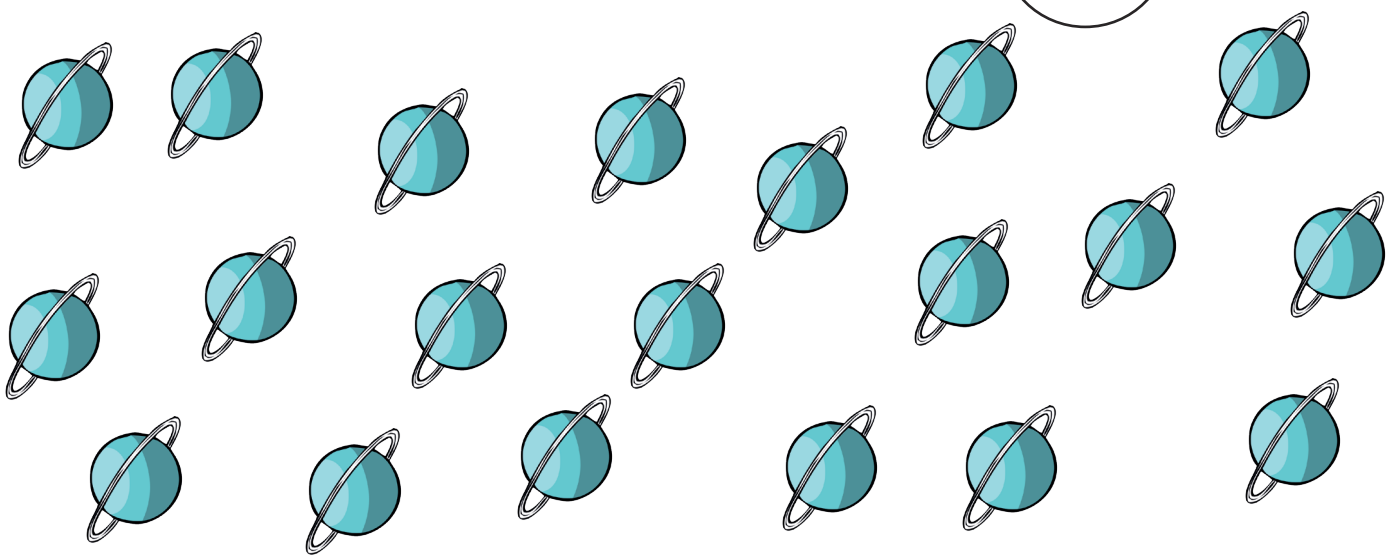

How many can you count? Write the answer in the circle.

visit twinkl.com